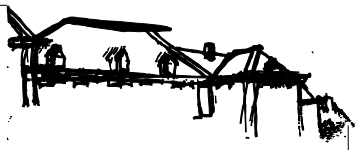

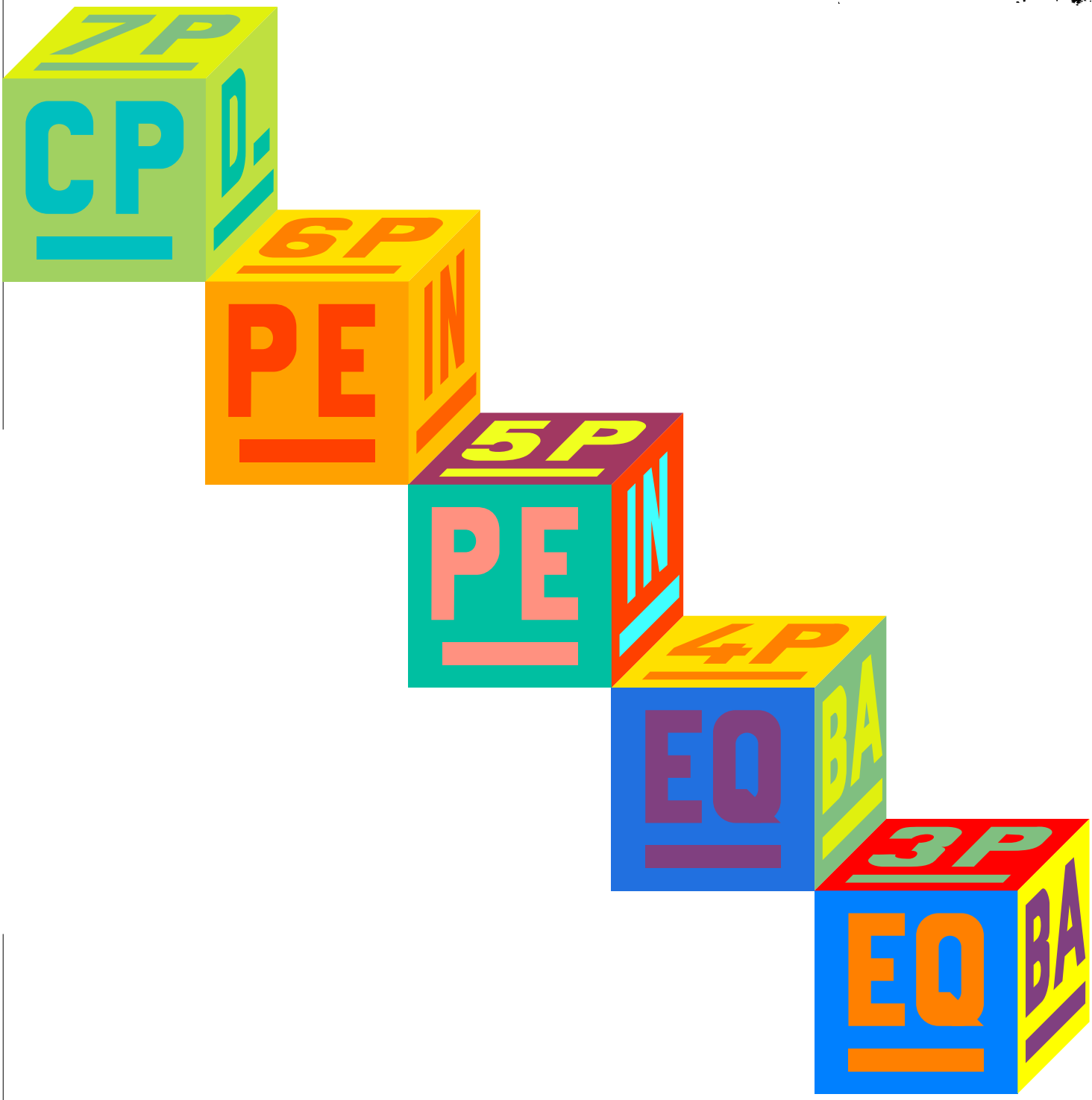

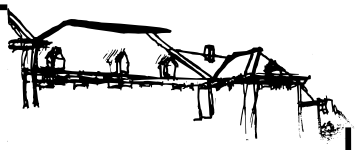

L. Bodart

Éch:	Date:	Nom

Classe:

rose exercice 15

Exe:

3P EQUIBALLE

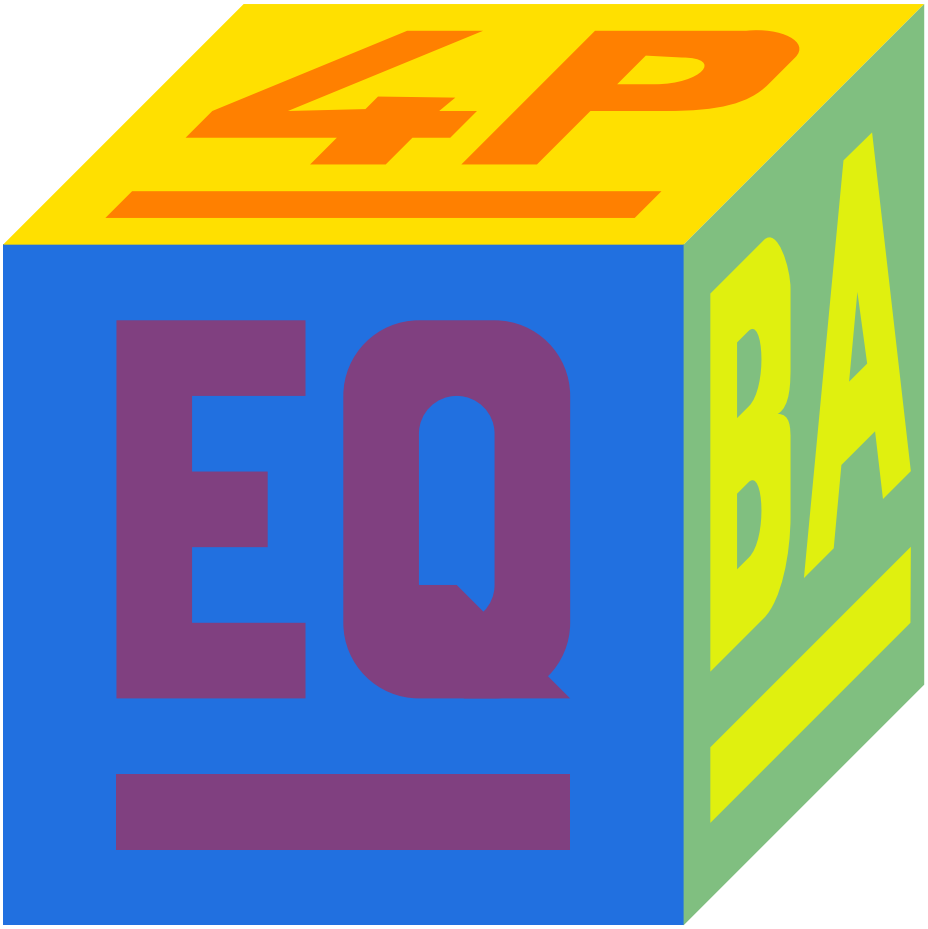

L. Bodart

Éch:	Date:	Nom	
			Classe:
	rose exercice 15		Exe:

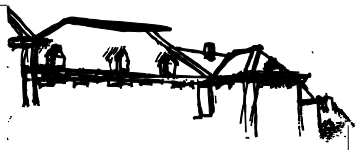

L. Bodart

Éch:	Date:	Nom	
			Classe:
	rose exercice 15		Exe:

5P PEN

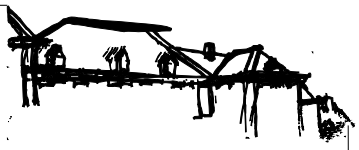

L. Bodart

Éch:	Date:	Nom

Classe:

rose exercice 15

Exe:

6P PEN

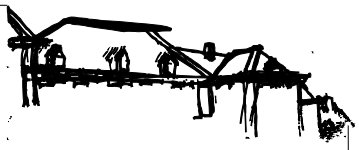

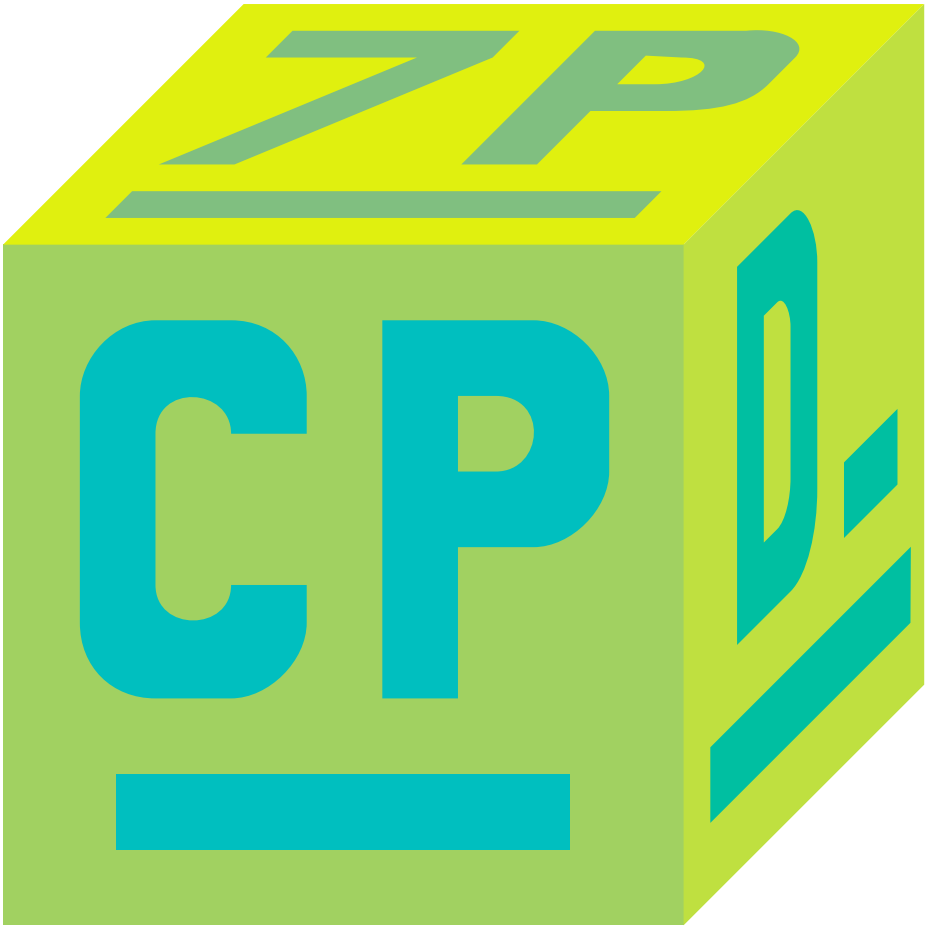

L. Bodart

Éch:	Date:	Nom

Classe:

rose exercice 15

Exe:

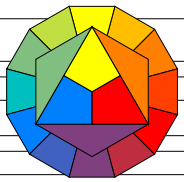

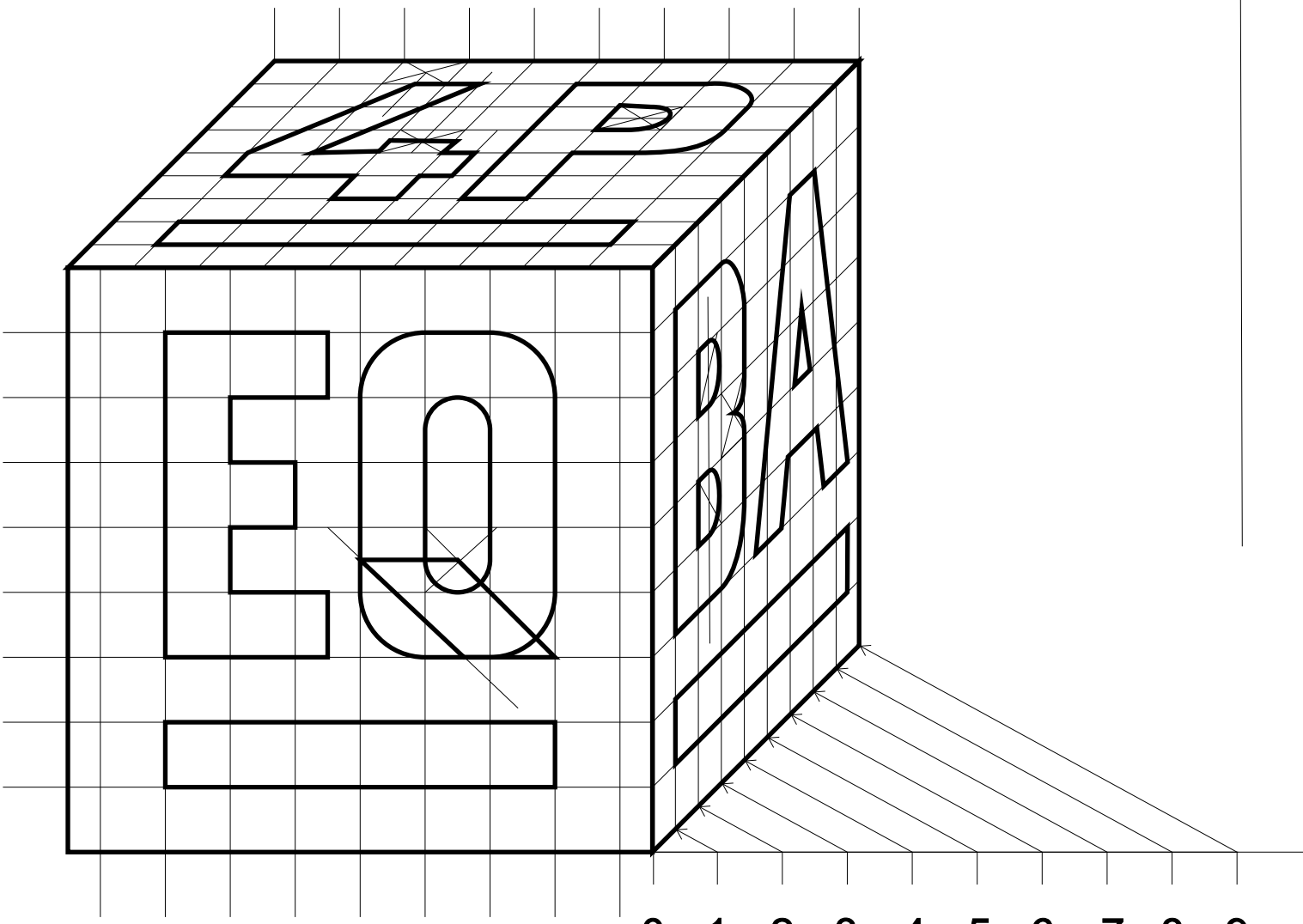

L. Bodart

Éch:	Date:	Nom

rose exercice 15

Classe:

Exe:

ICI, Diviser une droite par 9

Rejoindre
- le point 9 à l'extrémité
- tracer des parallèles de 8 à 1

L. Bodart

Éch:	Date:	Nom

Classe:

rose exercice 15

Exe:

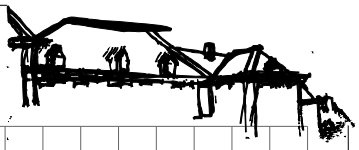

L. Bodart

Éch:	Date:	Nom

Classe:

rose exercice 15

Exe: